


Friday 19.06.20

Fluency

Flashback 4 Year 5 | Week 1 | Day 5



1) Work out $2,713 \times 8$

2) What is the perimeter of the square?

5 cm 


3) What is 5^2 ?


4) Max saves £15. He spends £2.50 on a magazine. How much does he have left?



19.06.20 Fluency

1) $2713 \times 8 = 21,704$



2) Perimeter of  cm
 $= 5 \times 4 = 20$ cm

3) $5^2 = 5 \times 5 = 25$

4) £15 - 2.50

Mentally - Subtract £2 = £13 then subtract 50p = £12.50

Formal:

