**Thursday 18.06.20** **WALT: Draw 3D shapes using isometric paper**

1 Draw the following shapes on the dotty paper below.

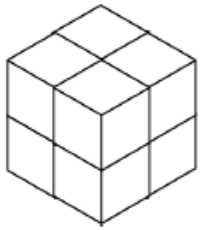

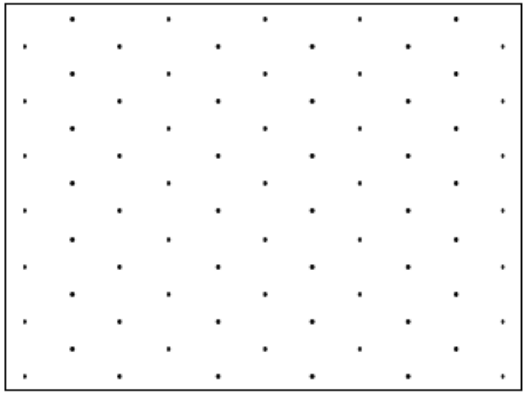

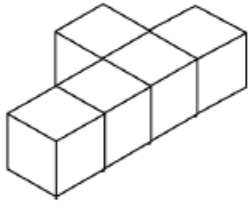

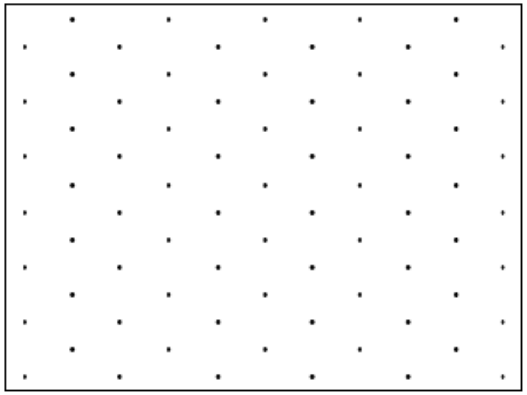

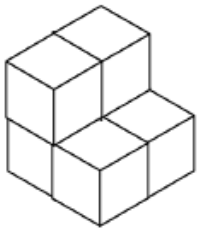

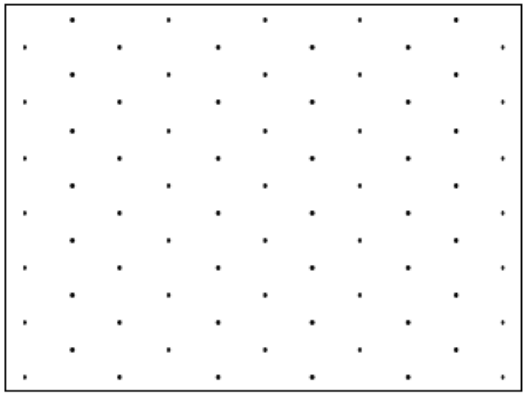

1 Draw a cube on the dotty paper below.

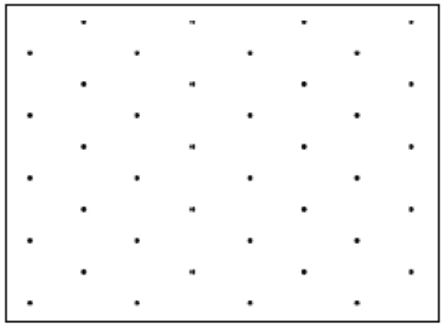

2 A cuboid measures $2cm^3$. Draw 2 different views of this on the dotty paper below.

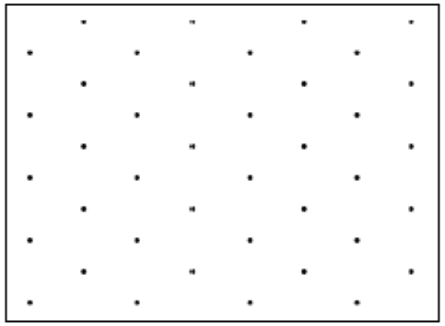

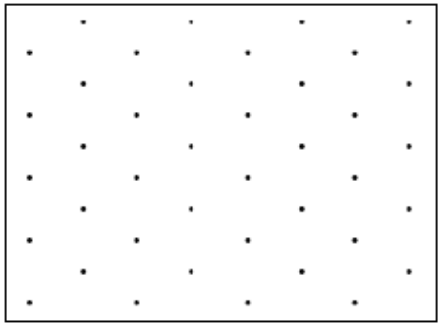

2 Draw two different shapes that have a volume of $3cm^2$ on the dotty paper below.

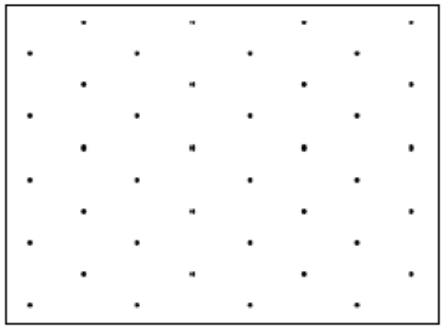

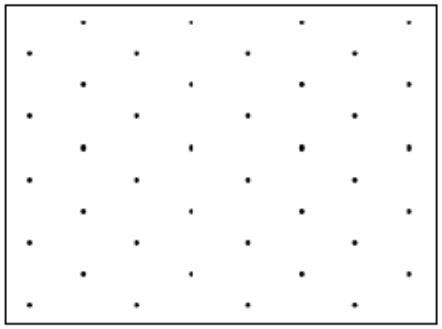