SPECIAL DELIVERY

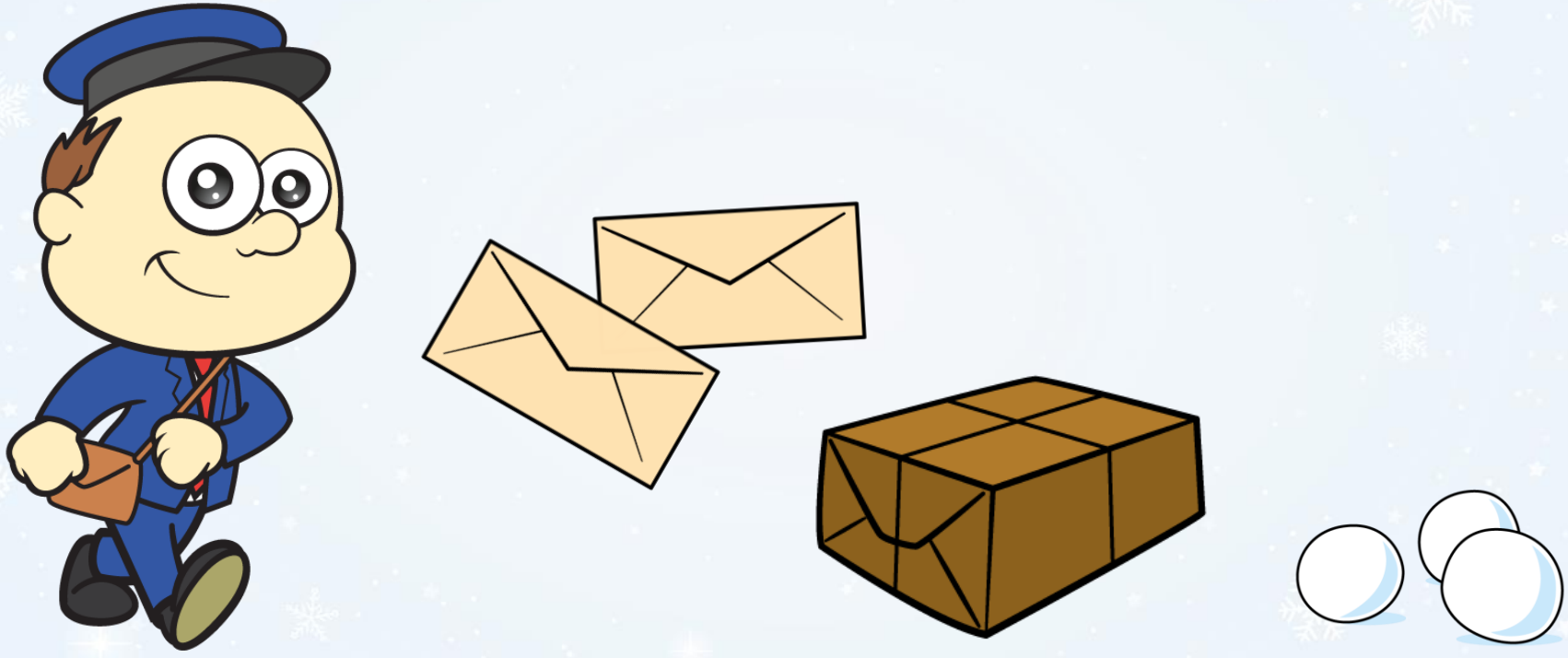

White Rose Maths

Have a think

Comparing

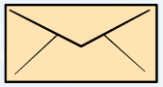

Mo, Whitney and Ron got letters in the mail.

Mo had 12 letters.
Whitney had 14 letters.
Ron had 11 letters.

Can you put the number of letters in order from smallest to greatest?

11, 12, 14

White Rose Maths

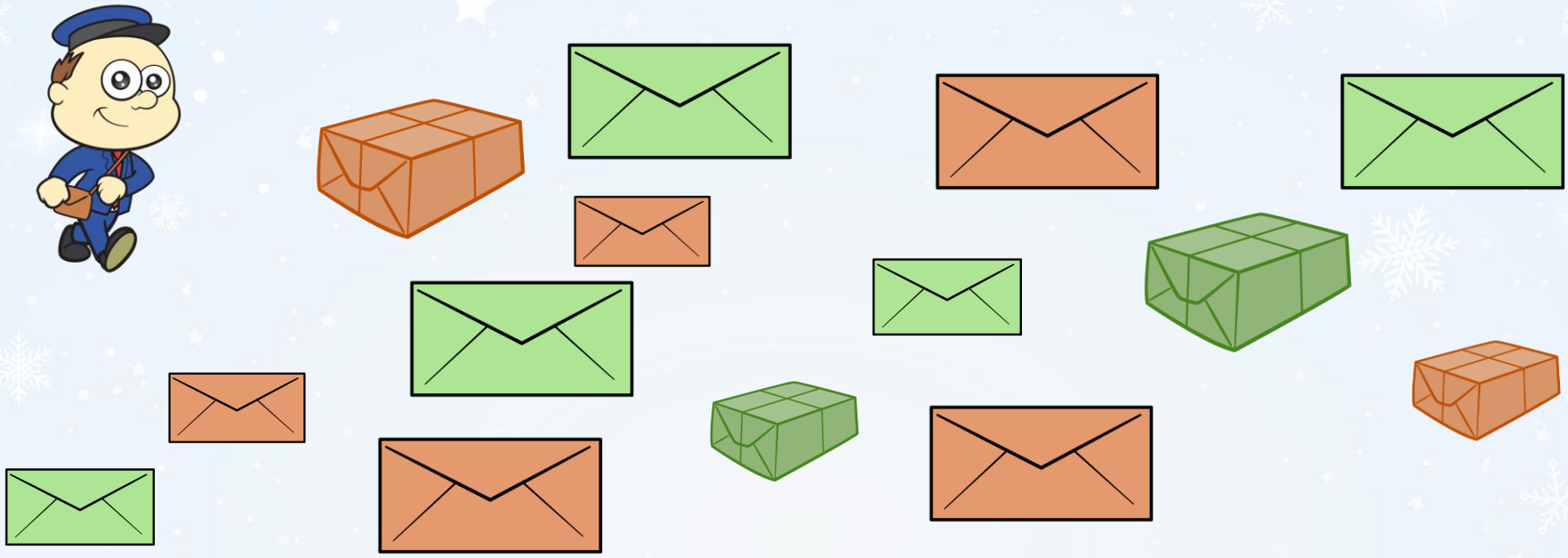

How many pieces of post arrived? 14

How could you sort them?

letters and parcels size colour

White Rose Maths

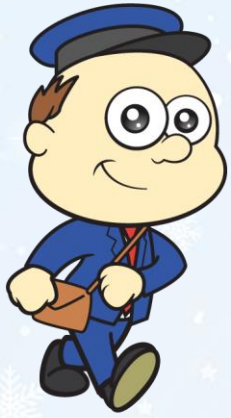

Try this!

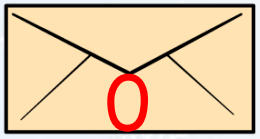

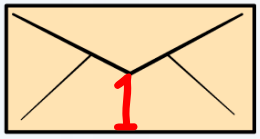

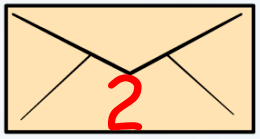

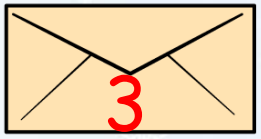

You can use envelopes or pieces of paper.

Write the numbers 0 – 20 on envelopes.

White Rose Maths

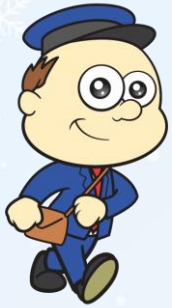

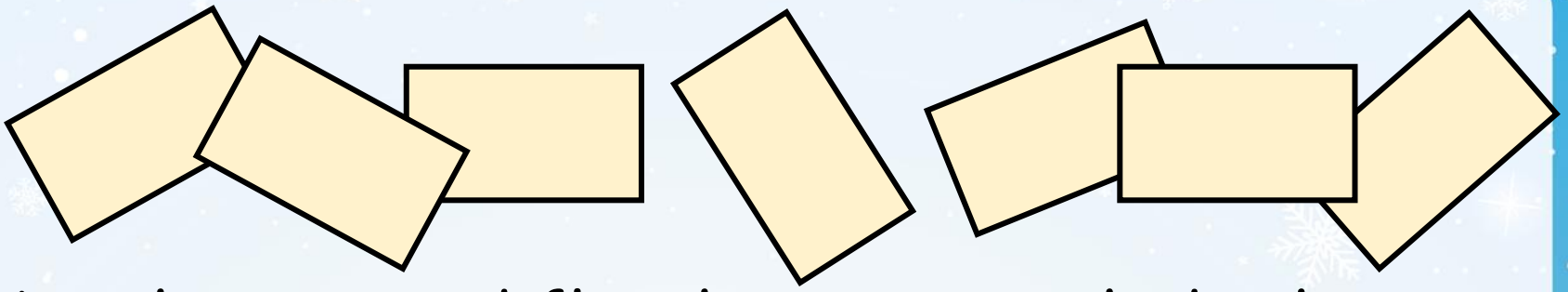

Mix them up and flip them over to hide the numbers.

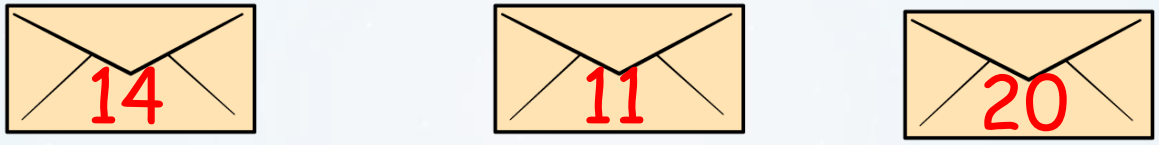

Pick 3 and put them in order from greatest to smallest.

White Rose Maths

Post

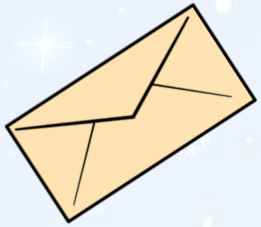

Jack and Tiny played a game.

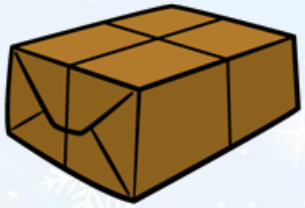

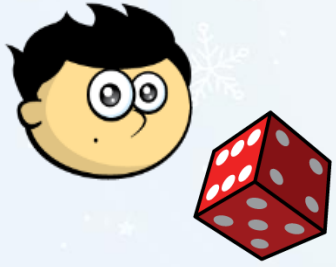

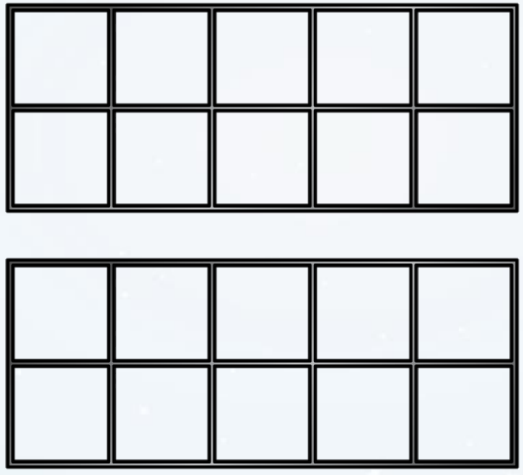

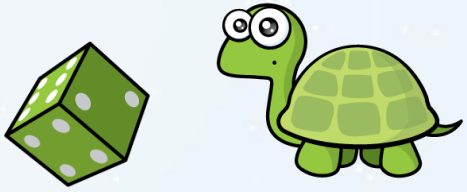

Who received the most letters in 3 days?

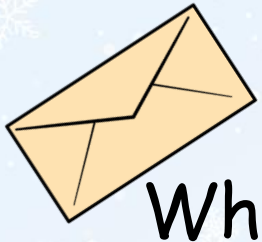

They need a dice and 2 ten frames each.

White Rose Maths

Post

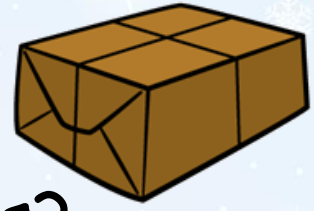

Who received the most letters in 3 days?

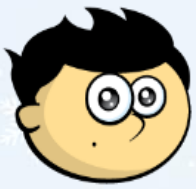

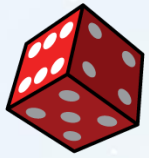

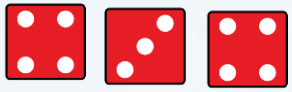

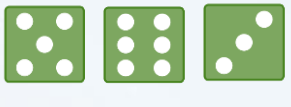

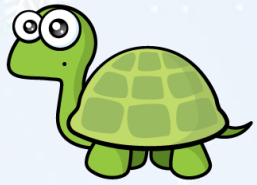

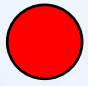

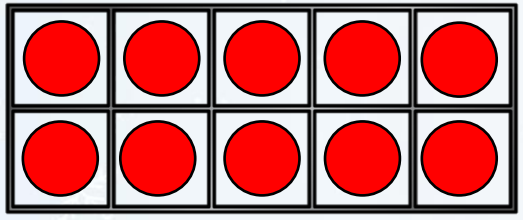

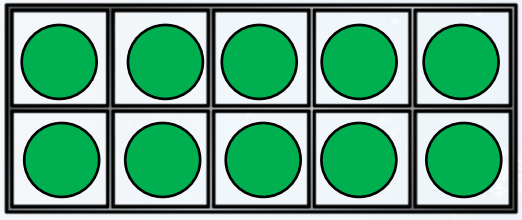

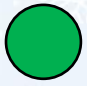

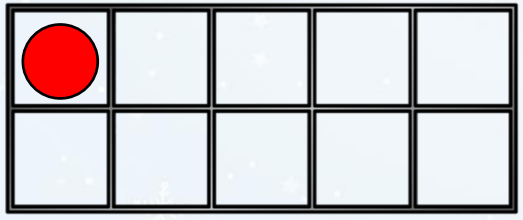

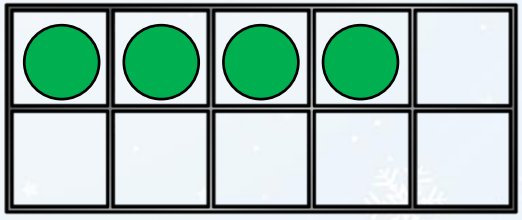

White Rose Maths

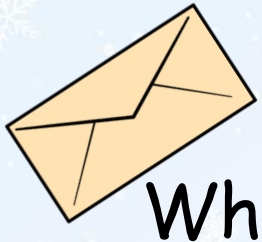

Post

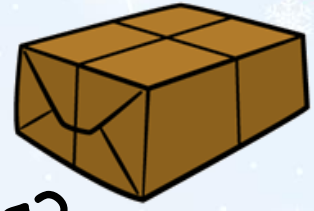

Who received the most letters in 3 days?

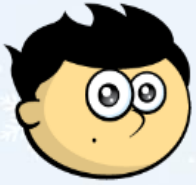

I had 11

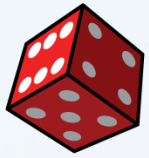

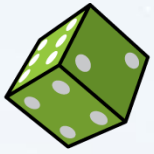

I had 14

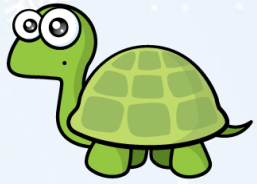

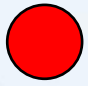

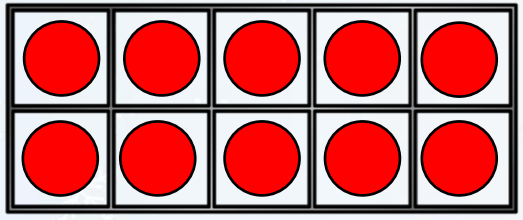

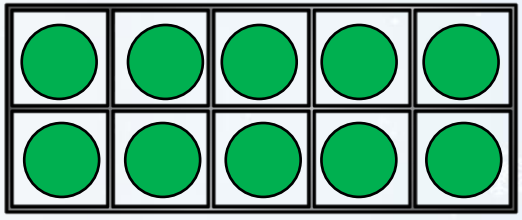

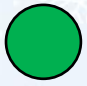

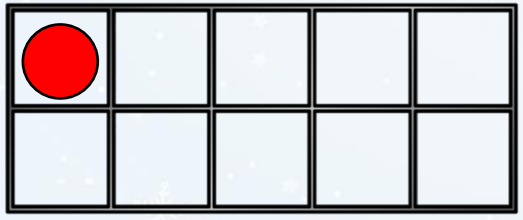

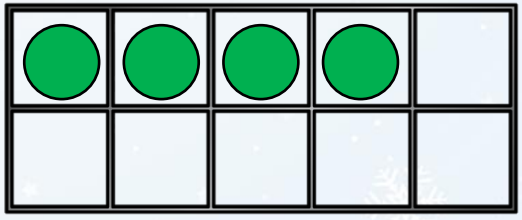

White Rose Maths

Post

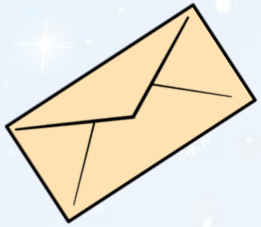

Try this game with a friend or 2!

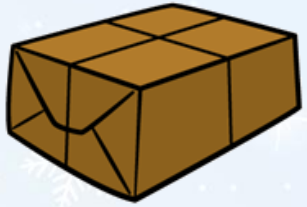

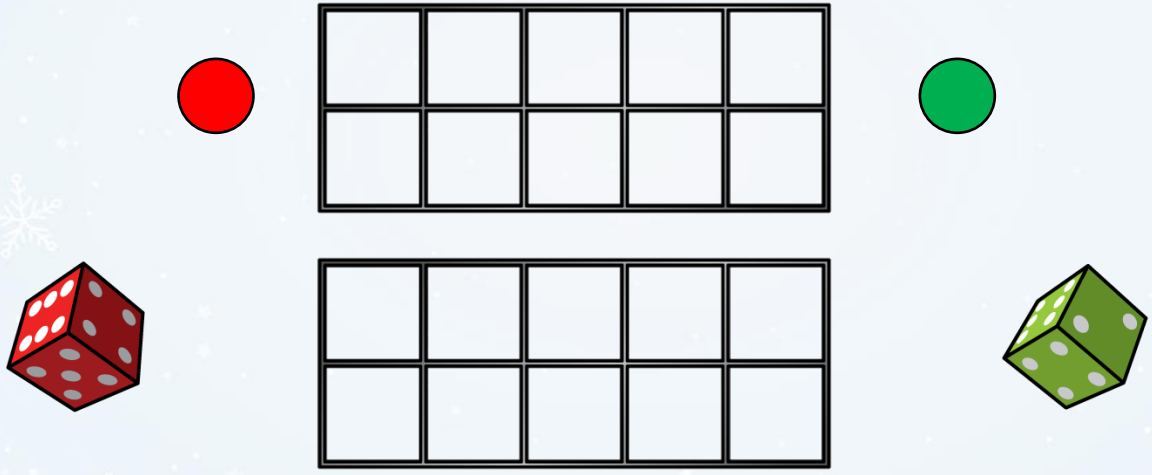

Who received the most letters in 3 days?

You need a dice and 2 ten frames each.

White Rose Maths