Back to School Subtraction up to 20

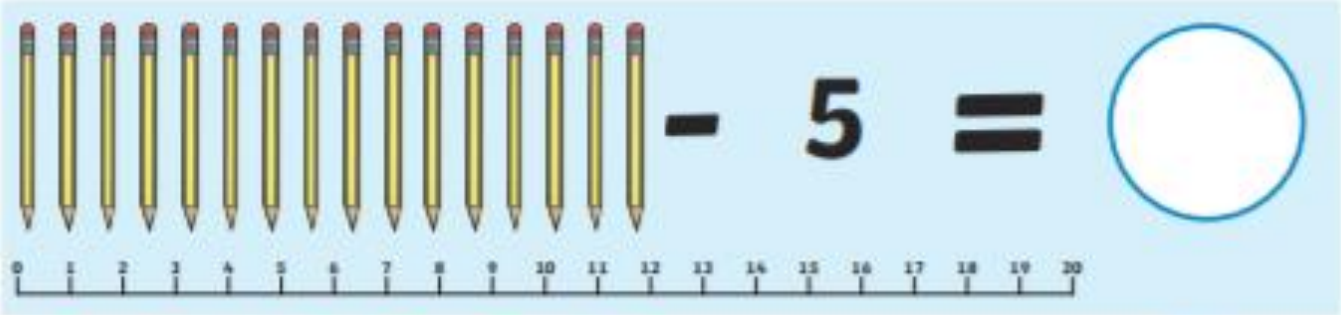

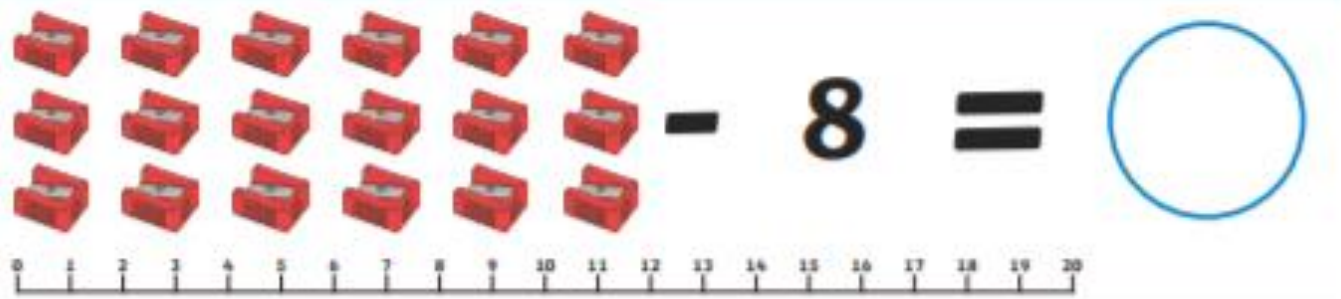

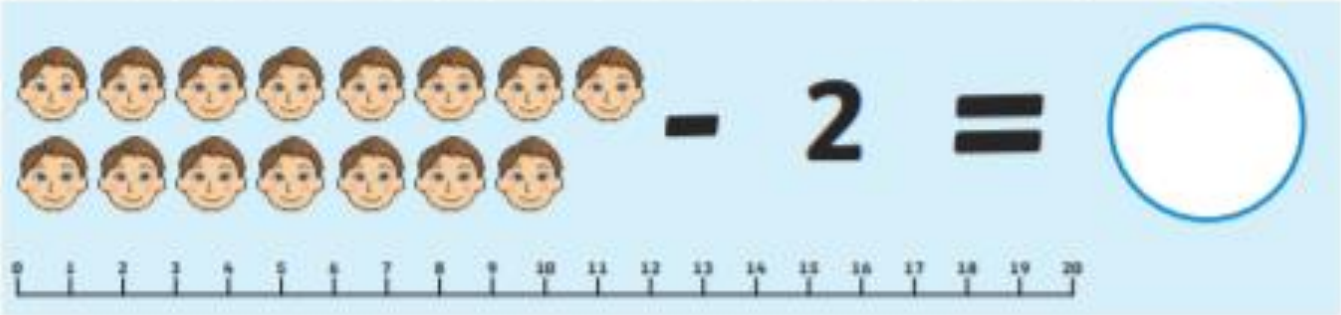

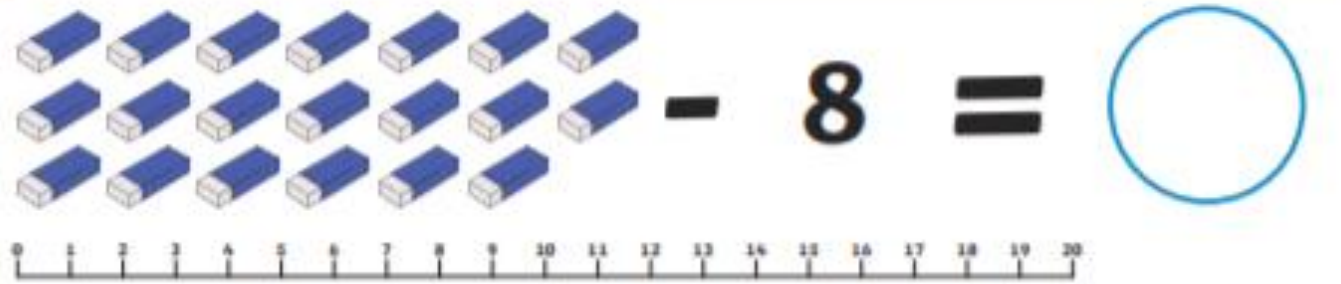

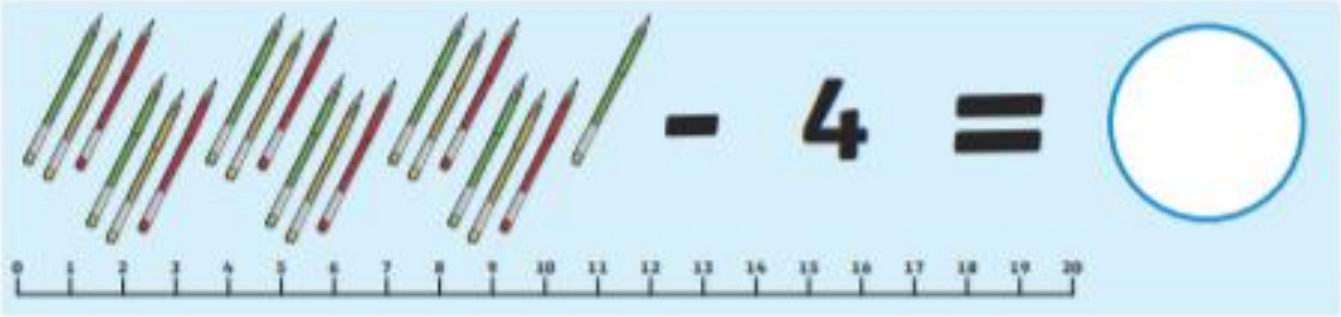

Write down the answers in the circles.